Wednesday 15th December 2021

LO: To count total amounts and use the symbols for pounds and pence

1 Complete the part-whole models.

a)

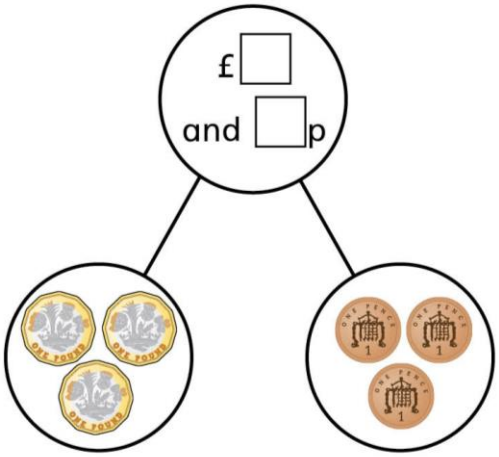

b)

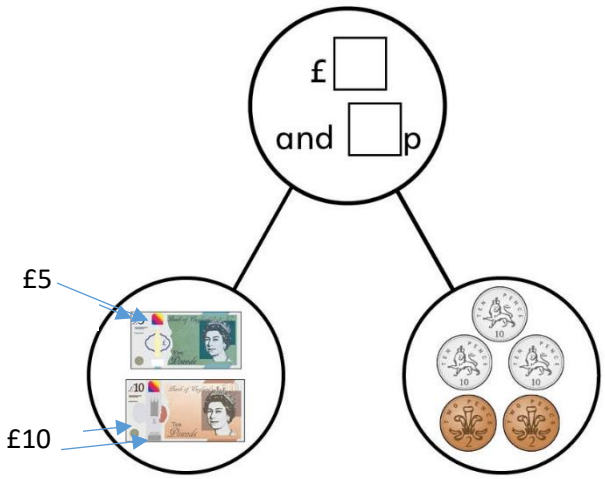

Practise your **pound** signs: £ _____

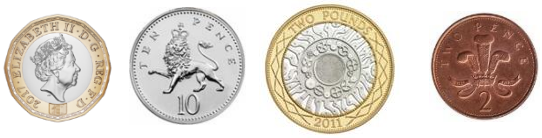 How much? _____	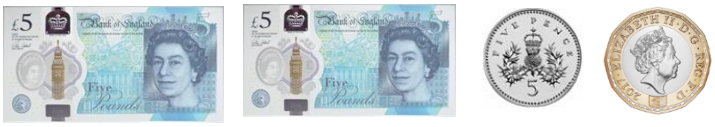 How much? _____
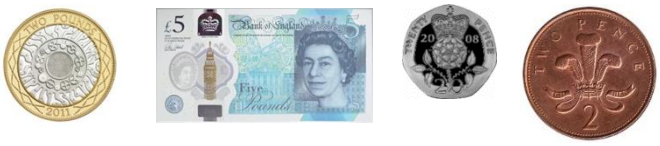 How much? _____	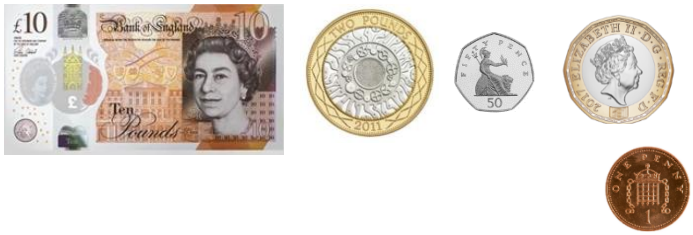 How much? _____

Now complete the below. Remember you use your '£' or 'p' sign each time:

Extension: Think of three different ways to make £1.26

Wednesday 15th December 2021

LO: To count total amounts and use the symbols for pounds and pence

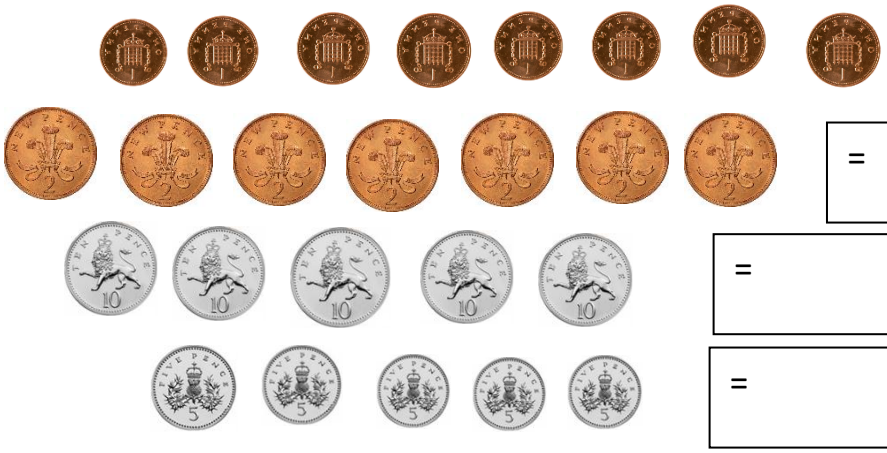

Count the money

=

=

=

=

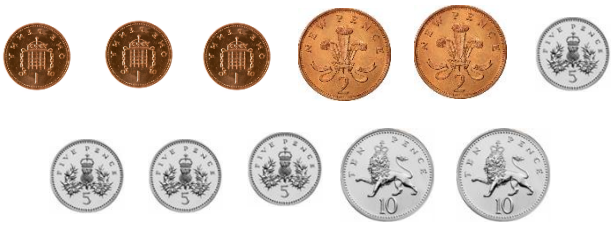

Count the money

=

=

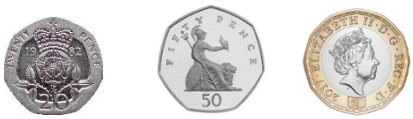

= _____ pounds and ____ pence

Written: _____

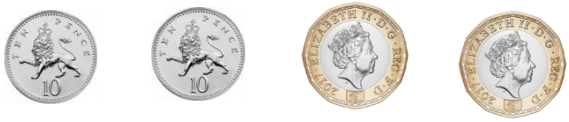

= _____ pounds and ____ pence

Written: _____

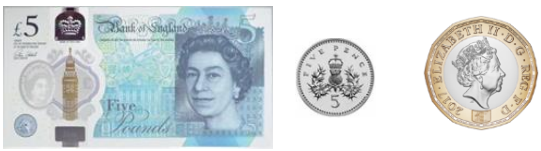

= _____ pounds and ____ pence

Written: _____